UNIT 5 WORKSHEET **1**

Properties of materials

NAME _____

CLASS _____

Identify the properties of the materials. Complete the chart.

Material	Elastic	Resistant	Fragile	Rigid	Flexible	Transparent	Opaque	Waterproof	Heat conductor	Heat insulator
a 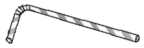					✓			✓		
b 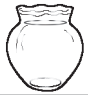										
c 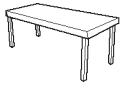										
d 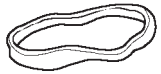										
e 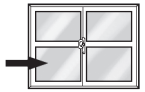										
f 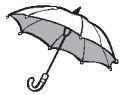										
g 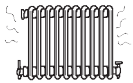										
h 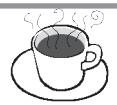										
i 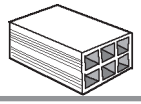										

- Ask the pupils to identify the objects and elicit what we might use each object for.
- Ask the pupils to complete the chart for each object.

Downloadable and photocopiable © Ediciones Bilingües, S.L.